# Compare 4-digit numbers

**1**

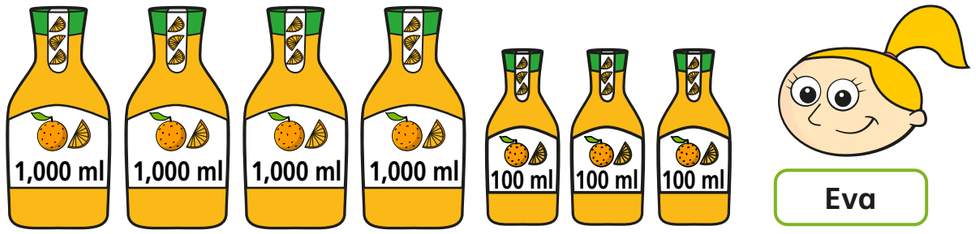

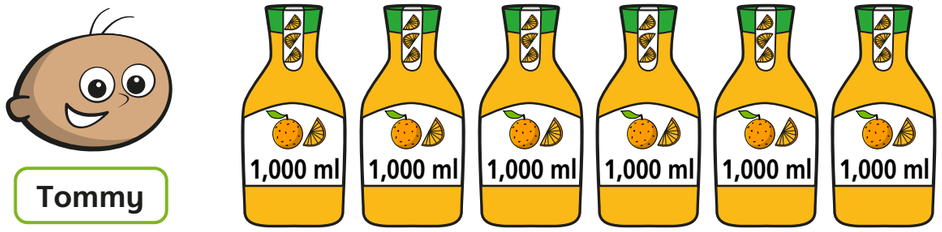

Who has the smaller amount of drink?

_____ has the smaller amount of drink.

Explain how you know.

_____

_____

**2** Which is the greater number? Tick your answer.

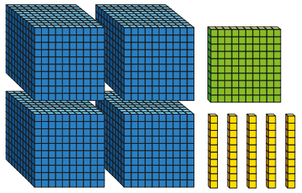

☐

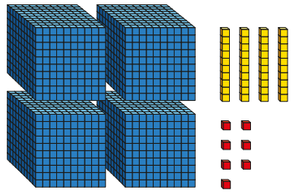

☐

**3** Which number is greater? Tick your answer

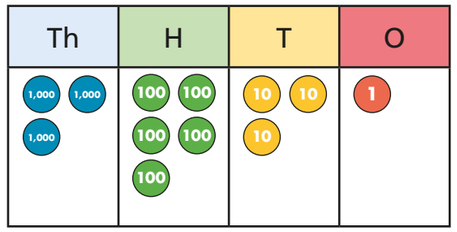


☐

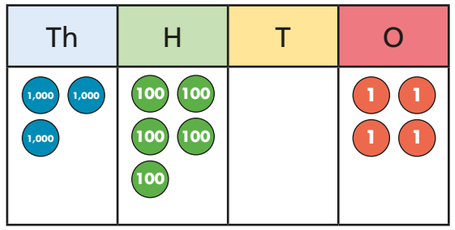


☐

**4** Circle all the numbers greater than 4,500

**7,000** **3,960** **4,499** **985** **4,526**

**5** Write <, > or = to compare the numbers.

**a)**

| Th | H | T | O |
|---|---|---|---|
| 1 | 4 | 9 | 0 |

○

| Th | H | T | O |
|---|---|---|---|
| 2 | 0 | 7 | 5 |

**b)**

| Th | H | T | O |
|---|---|---|---|
| 6 | 2 | 0 | 1 |

○

| Th | H | T | O |
|---|---|---|---|
| 6 | 2 | 3 | 5 |

**c)**

| Th | H | T | O |
|---|---|---|---|
| 7 | 0 | 0 | 5 |

○

| Th | H | T | O |
|---|---|---|---|
| 6 | 9 | 2 | 7 |

© White Rose Maths 2019

**6** Write the missing phrase.

is less than | is greater than

**a)** 4,720 _____ 4,635

**b)** 5,100 _____ 800

**c)** 3,195 _____ 3,591

**d)** 2,000 _____ 7,999

**7** Which is the more expensive car?

**A**

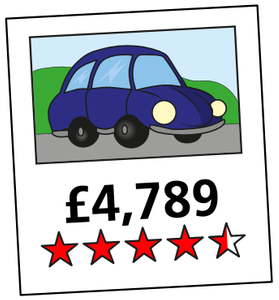


**B**

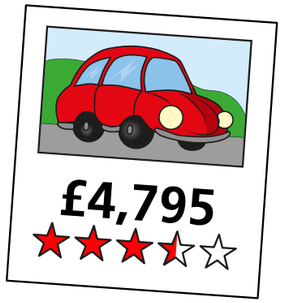


_____

Describe the steps you used to compare the car prices.

**8** Write <, > or = to compare the numbers.

**a)** 6,000 ◯ 3,981

**b)** 4,512 ◯ 4,521

**c)** 900 ◯ 1,200

**d)** 32 ◯ 2,000

**e)** £6,418 ◯ £6,419

**9** Teddy and Scott have some digit cards.

| 1 | 4 | 5 | 7 |
|---|---|---|---|

Teddy makes the number 4,571

Scott says his number is greater than Teddy's.

Teddy says Scott's number must start with a 5

Is Teddy correct? Explain how you know.

_____

_____

**10** What could the missing digits be?

**a)** 4,523 is greater than 4,5__7

**b)** 7,000 < __,513

**c)** 3,854 > 3,85__

**d)** 5,650 > 4,__ 7__

**11** Write all the possible missing digits.

**a)** 2,778 is less than 2,7__4

_____

**b)** 6,000 > __,259

_____

© White Rose Maths 2019