Compare and order numbers to 100,000

1 Rosie and Jack have each made a number.

Rosie's number

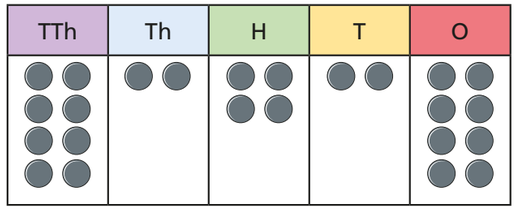

Jack's number

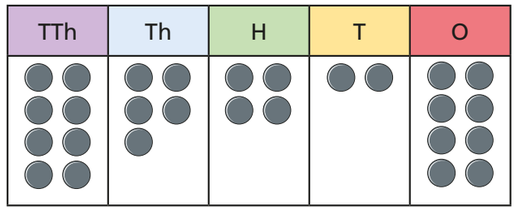

a) Who has made the greater number? How do you know?

_____

_____

b) Draw counters on the place value chart to show a number that is greater than both Rosie's and Jack's.

TTh	Th	H	T	O

2 Use 5 counters to make four different numbers on a place value chart.

a) Write your numbers.

_____

_____

b) Write your numbers in order from smallest to greatest.

_____

_____

3 Circle the greater number in each pair.

a) 10,000 1,000

b) 2,300 3,200

c) 34,975 9,345

d) 5,400 4,500

e) 56,000 6,500

f) 9,999 99,999

4 Write the numbers in order starting with the smallest.

a) 9,000 908 972 99 90,000

_____

b) 700 72 576 907 27

_____

© White Rose Maths 2019

5 Write <, > or = to compare the numbers.

a) 908 ◯ 909

b) 81,227 ◯ 80,999

c) 7,163 ◯ 7,262

d) 982 + 1 ◯ 984 – 1

e) 200 ◯ 29

f) 300 + 27 ◯ 200 + 127

g) 4,000 + 10,000 ◯ 13,000

h) 19,000 + 70 + 200 ◯ 19,270

6 Here are 5 digit cards.

8	5	7	4	9

a) How many different 5-digit numbers can you make between 50,000 and 55,000 using the digit cards?

_____

_____

_____

b) Write your answers in descending order.

_____

_____

7 Write <, > or = to compare the numbers.

a) XXVII ◯

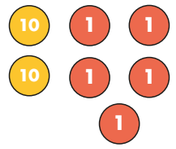

b)

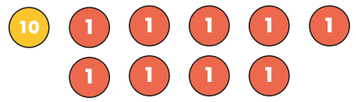

◯ XCI

8

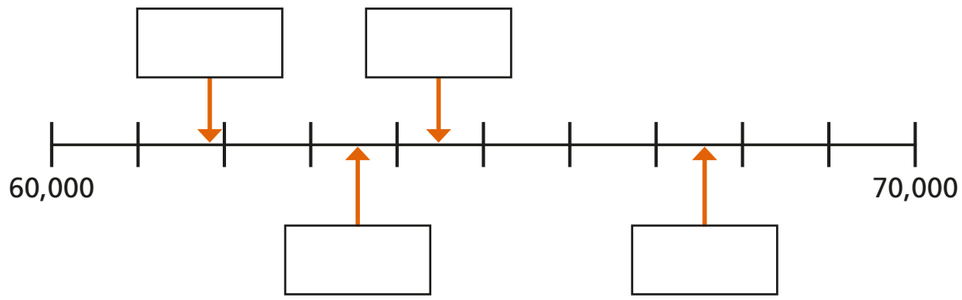

Use these numbers to label the number line.

67,550 63,570 64,450 61,800

9 Write all the possible digits that could make each statement correct.

a) 9,751 < 9,_83 _____

b) 9,751 < 9,_15 _____

c) 9,751 < 9,7_6 _____

© White Rose Maths 2019